Prénom : ..... Date : .....

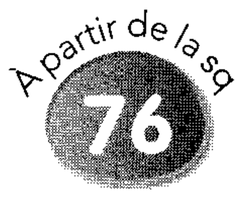

Calcul réfléchi : le passage à la dizaine (1)

Vérifie et **complète** les égalités.

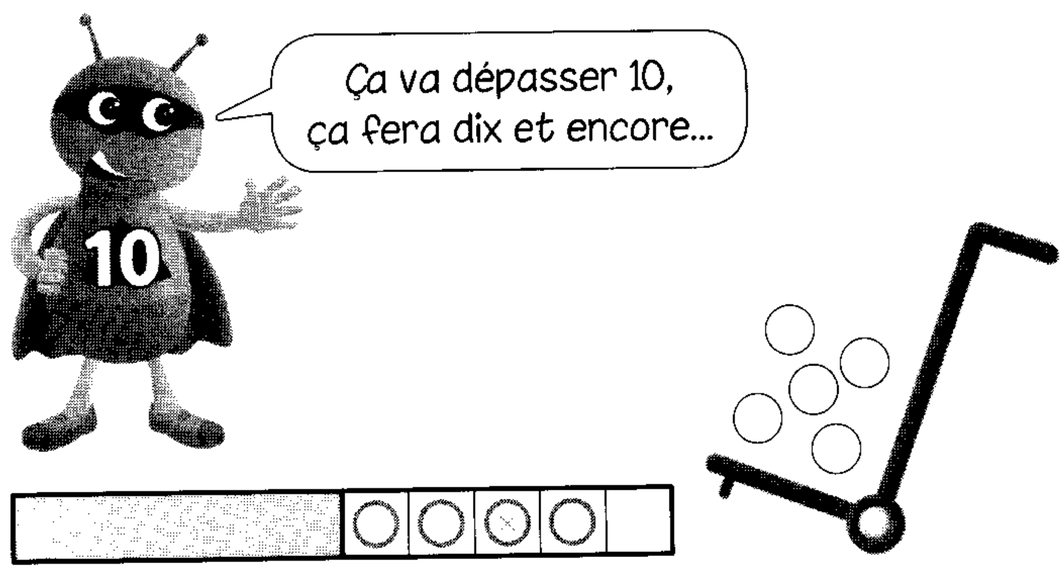

Picbille calcule 9 + 5.

9 + 5 = ...

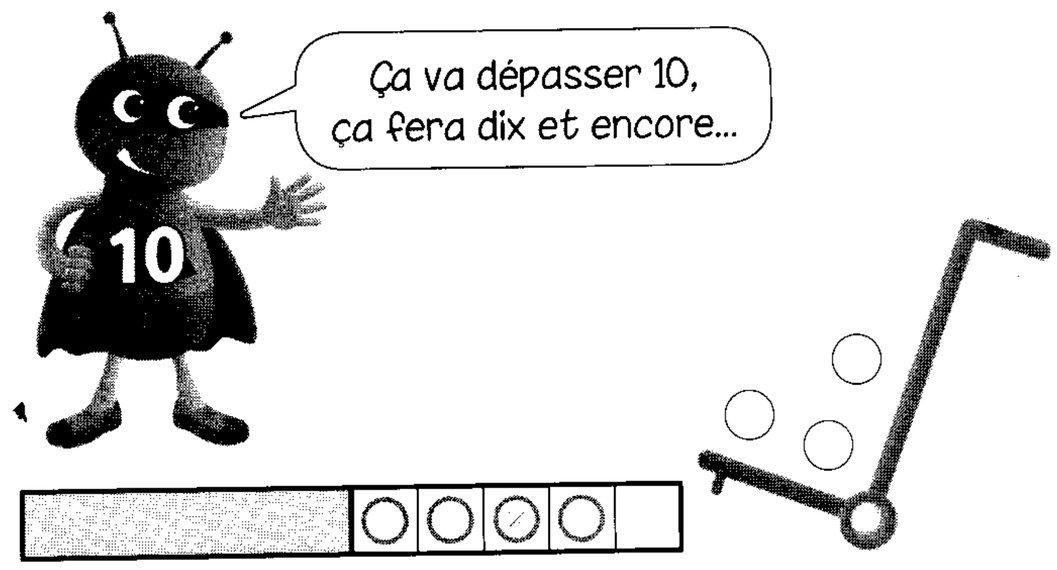

Picbille calcule 9 + 3.

9 + 3 = ...

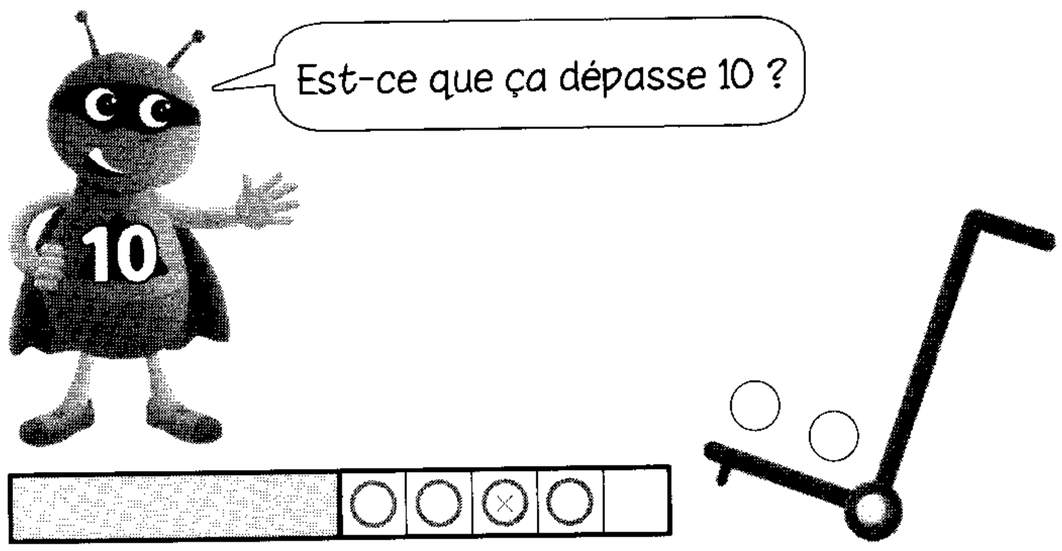

Picbille calcule 9 + 2.

9 + 2 = ...

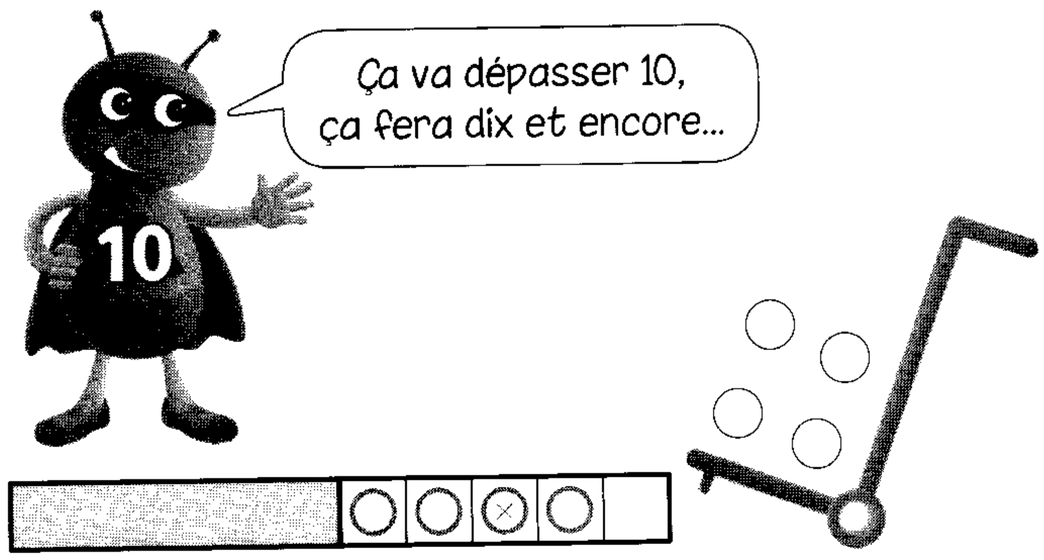

Picbille calcule 9 + 4.

9 + 4 = ...

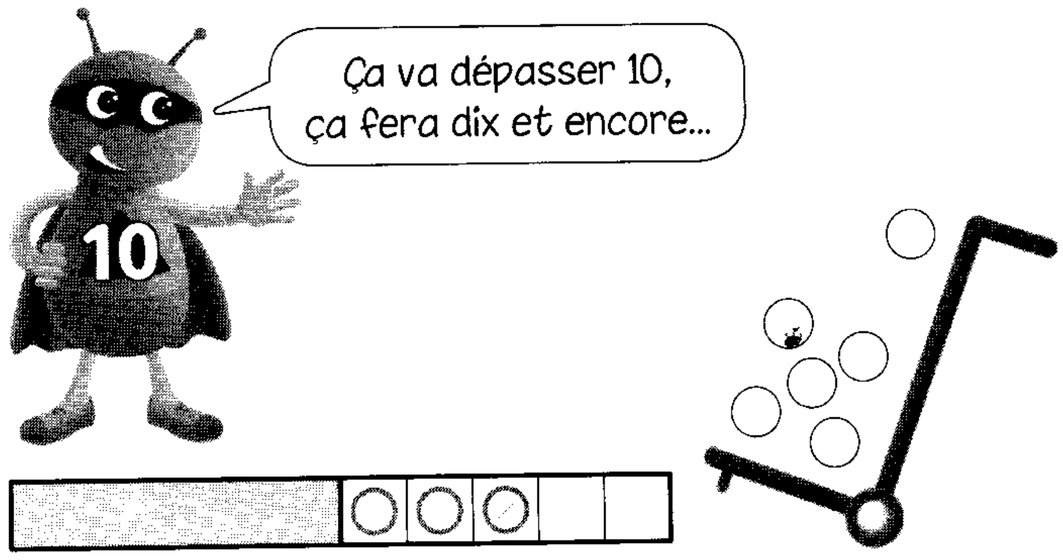

Picbille calcule 8 + 6.

8 + 6 = ...

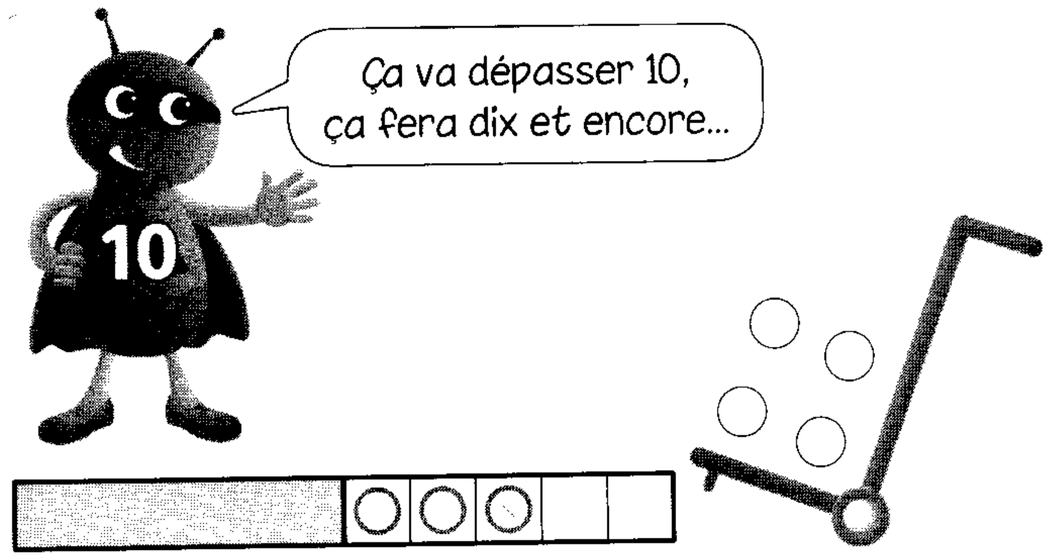

Picbille calcule 8 + 4.

8 + 4 = ...