Exercices

Reconnaître et décrire des solides

1 **Classe ces solides en deux groupes**

Les polyèdres :

.....

.....

Les non polyèdres :

.....

.....

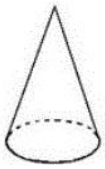
1 Le cône

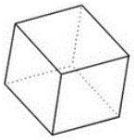
2 Le cube

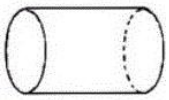
3 Le cylindre

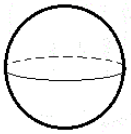
4 La sphère

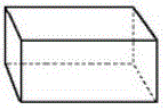
5 Le pavé

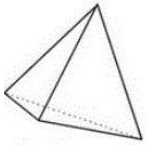
6 Le tétraèdre

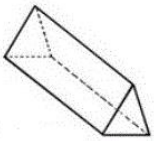
7 Le prisme

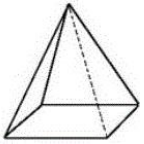
8 La pyramide

2 **Complète le tableau**

Solide	Nombre de faces	Nombre de sommets	Nombre d'arêtes
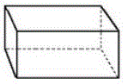 pavé	.....	.....	.....
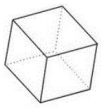 cube	.....	.....	.....
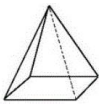 pyramide	.....	.....	.....
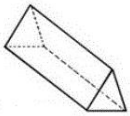 prisme	.....	.....	.....
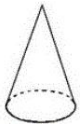 cône	.....	.....	.....